1

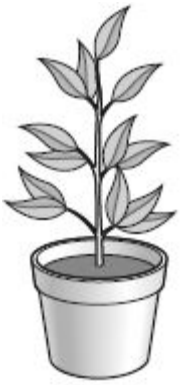

Ajay's plant was **11** centimetres tall.

It grows **7** centimetres taller.

How tall is the plant now?

cm

2

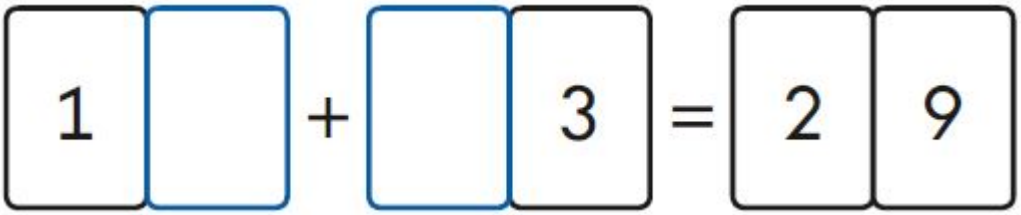

Put a **digit** into each empty box to make the calculation correct.

3 Sam plays a maths game.

Each 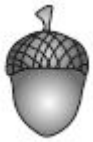 is equal to **2** points.

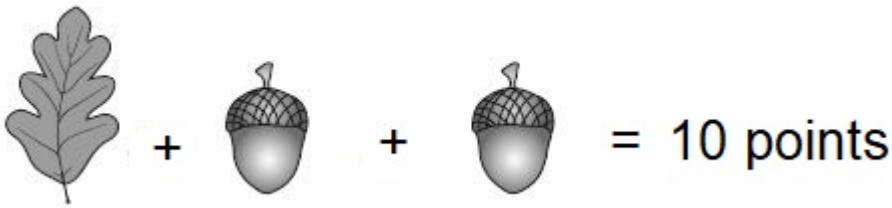

How many points is **one** 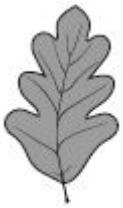 equal to?

points

4

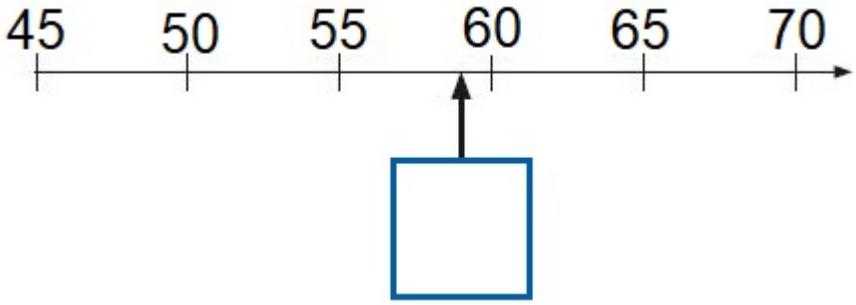

Write the correct number in the box.

5

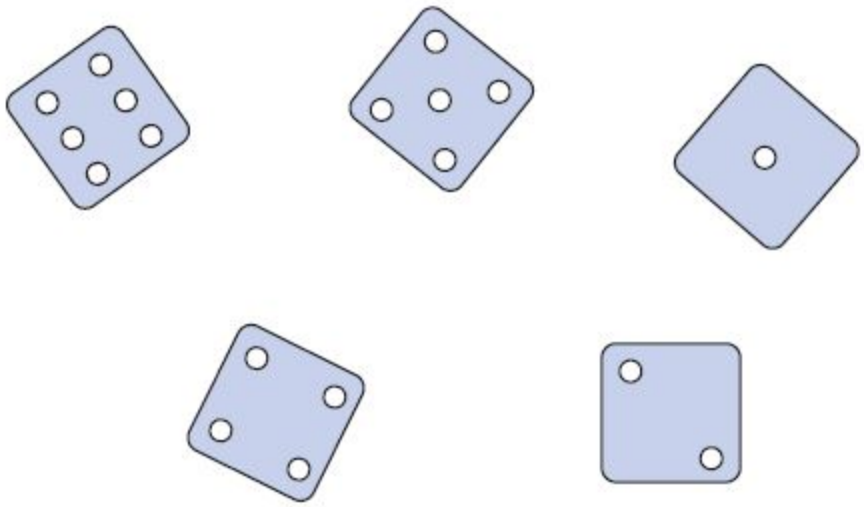

Circle the **three** dice that add up to **13**

6

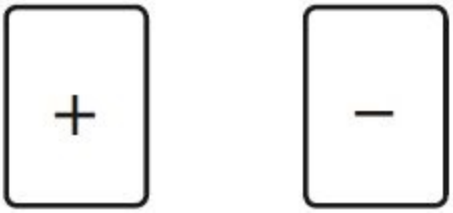

Here are two cards.

Choose a card to make each calculation correct.

One is done for you.

4 [+] 1 = 5

23 [ ] 1 = 22

40 [ ] 1 = 39

19 [ ] 1 = 20